Graduated Cylinders

Name:

Determine how much liquid is in each graduated cylinder.

1)

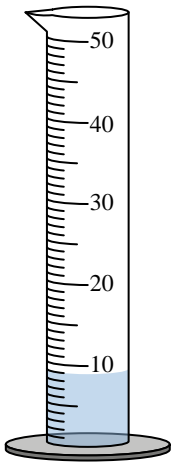

2)

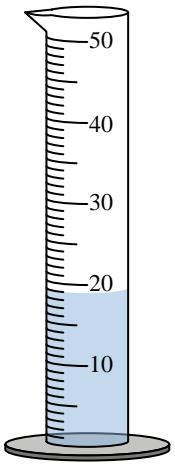

3)

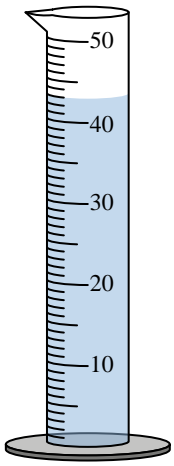

4)

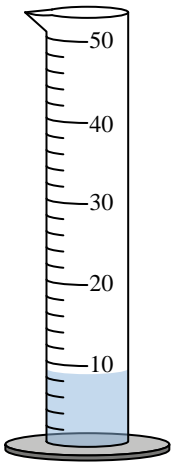

5)

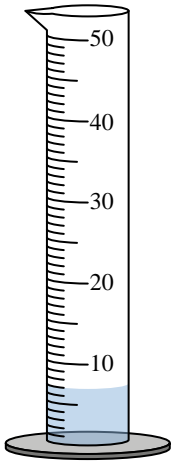

6)

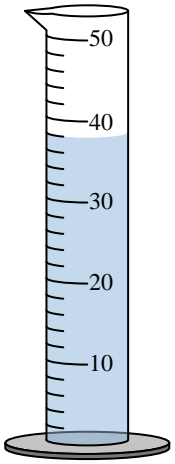

7)

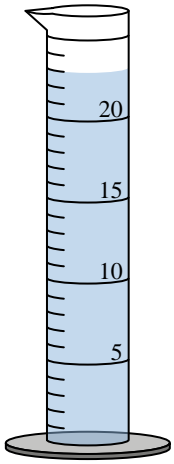

8)

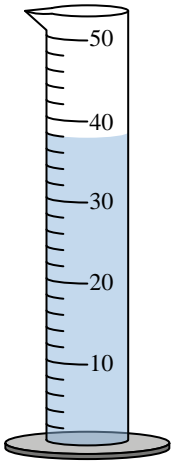

Answers

1. _____
2. _____
3. _____
4. _____
5. _____
6. _____
7. _____
8. _____
9. _____
10. _____

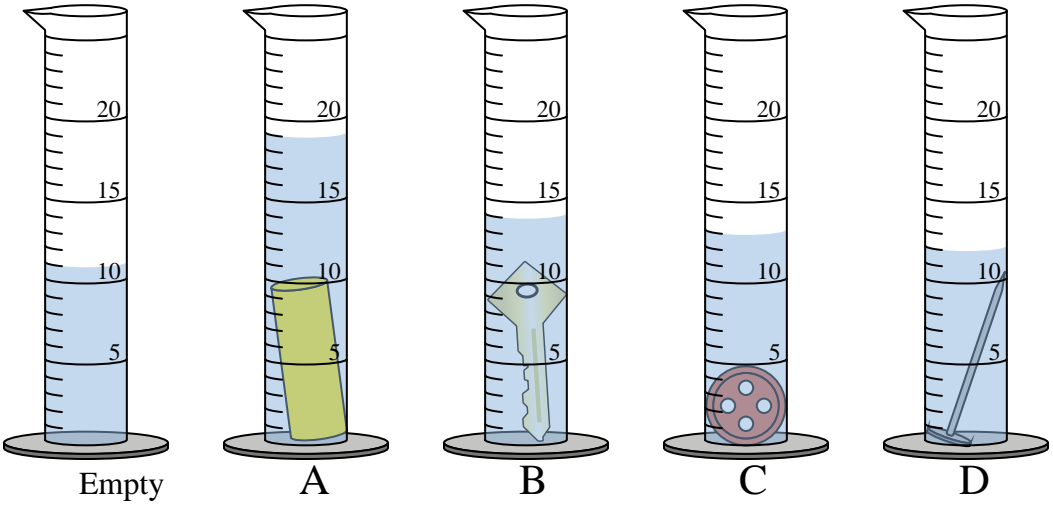

Four different objects were placed in a graduated cylinder 1 at a time:

9) Which object had the greatest volume?

10) Which object had the least volume?

1-10	90	80	70	60	50	40	30	20	10	0